Dividing shapes into equal parts

Grade 1 Fractions Worksheet

Divide each shape into the number of equal parts shown.
Remember, all parts must be identical!

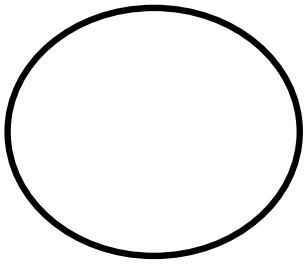

halves (2 parts)

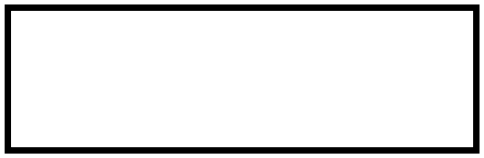

thirds (3 parts)

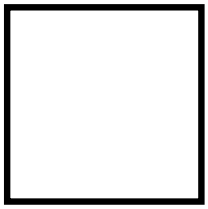

quarters (4 parts)

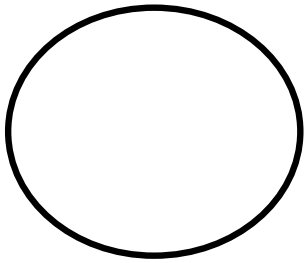

quarters (4 parts)

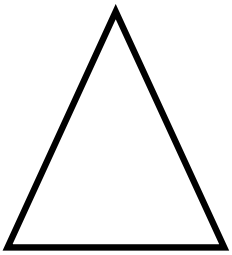

halves (2 parts)

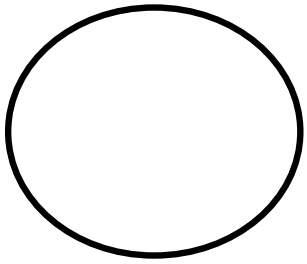

eights (8 parts)

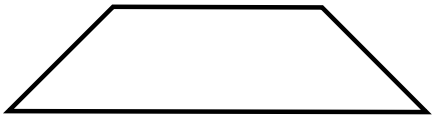

halves (2 parts)

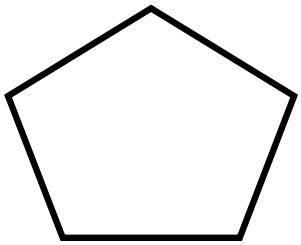

fifths (5 parts)

Dividing shapes into equal parts

Grade 1 Fractions Worksheet

Divide each shape into the number of equal parts shown.
Remember, all parts must be identical!

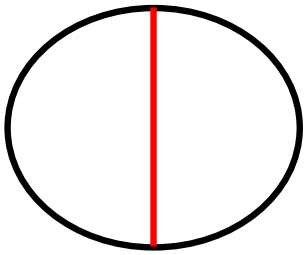

halves (2 parts)

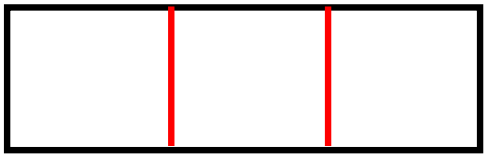

thirds (3 parts)

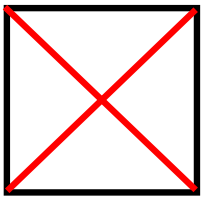

quarters (4 parts)

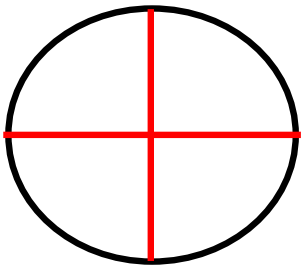

quarters (4 parts)

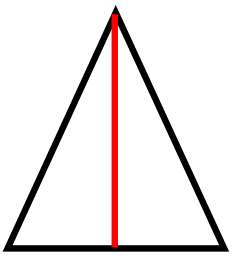

halves (2 parts)

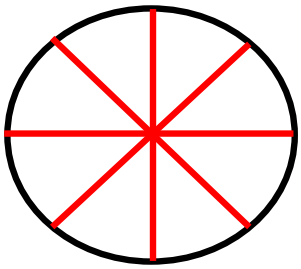

eights (8 parts)

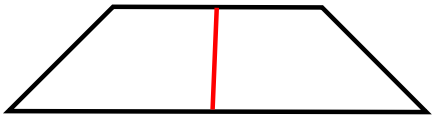

halves (2 parts)

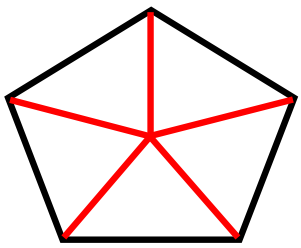

fifths (5 parts)